(★ ★ ★ ★ ★)

1/ Observe attentivement ce tableau et complète-le (les deux premières lignes sont complètes).

Inéquation	Représentation graphique des solutions
$x \leqslant 7$	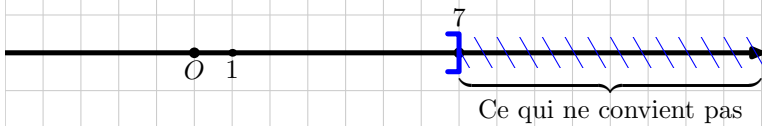
$x > -2$	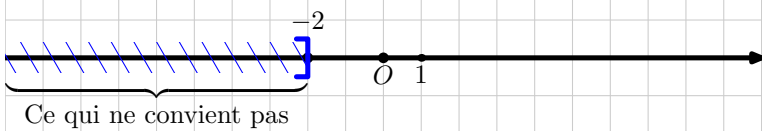
$x \ldots 2$	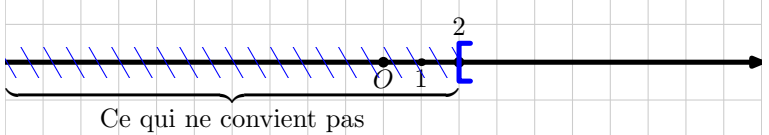
$x \ldots\ldots$	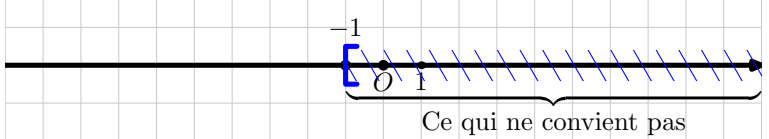
$x < 4$	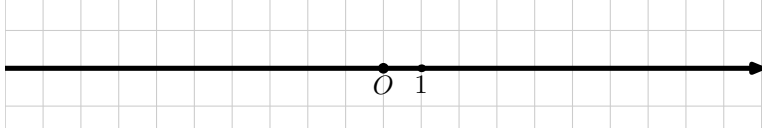
$x \geqslant -3$	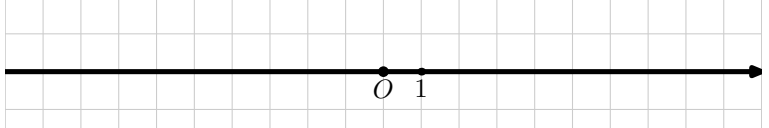

2/ Que représente le crochet ?

Activité d'introduction à la représentation graphique des solutions d'une inéquation.